Sheet 1

Practice Sheet Mild

Paying with exact amounts

Find two different ways to pay for each fruit – which uses the smallest number of coins?

	Set 1	Set 2
17p 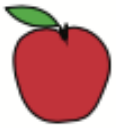		
28p 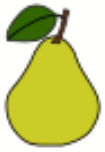		
41p 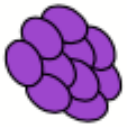		
36p 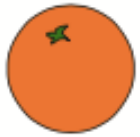		
52p 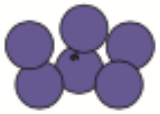		

Paying with exact amounts (mild)

	Set 1	Set 2
17p 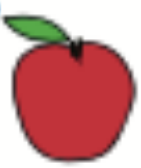	10p, 5p, 2p uses fewest coins	e.g. 10p, 5p, 1p, 1p
28p 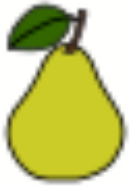	20p, 5p, 2p, 1p uses fewest coins	e.g. 10p, 10p, 2p, 2p, 2p, 1p, 1p
41p 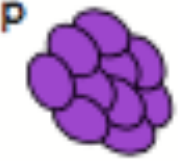	20p, 20p, 1p uses fewest coins	e.g. 20p, 10p,10p, 1p
36p 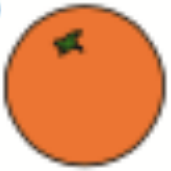	20p, 10p, 5p, 1p uses fewest coins	e.g. 10p, 10p, 10p, 5p, 1p
52p 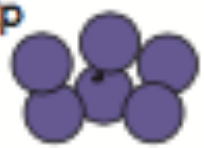	50p, 2p uses fewest coins	e.g. 20p, 20p, 10p, 2p