Practice Sheet Mild

Faces and vertices

Complete the table – you may use some shapes to help.

Shape	*Number of faces*	*Number of vertices*
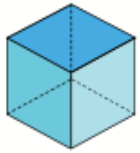		
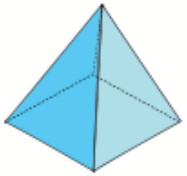		
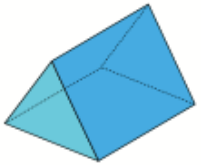		

Challenge

Find one more 3-D shape and add its information to the table.