# Practice Sheet Hot

## Faces, vertices and edges

Complete the table – you may use some shapes to help.

| *Shape* | *Number of faces* | *Number of vertices* | *Number of edges* |
|---|---|---|---|
| 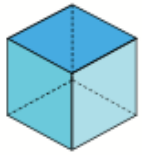 | | | |
| 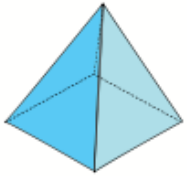 | | | |
| 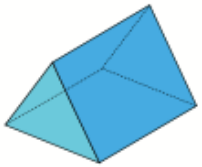 | | | |
| | | | |

**Challenge**

Find one more 3-D shape and add its information to the table.